Middle School Science

Name: Date:

Looking at Cells Worksheet One

This worksheet accompanies slides 2 & 3 of *Looking at Cells.ppt*

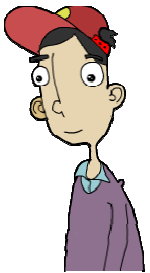

What is the difference between onion and cheek cells?

Complete the activities below…

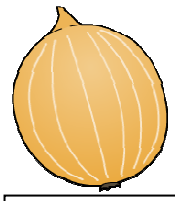

1. Using a pencil, draw sketches of the onion and check cells.
   Note below what magnification you used to view the cells.

Onion cells	**Cheek cells**

Magnification: x …… **Magnification: x** ……

2. Label your sketches to indicate any organelles or structures that you saw.

3. Using your knowledge about cells, list the differences between onion and cheek cells

……

……

……

© Boardworks Ltd 2010

Middle School Science

Name: Date:

Looking at Cells Worksheet Two

This worksheet accompanies slide 4 of *Looking at Cells.ppt*

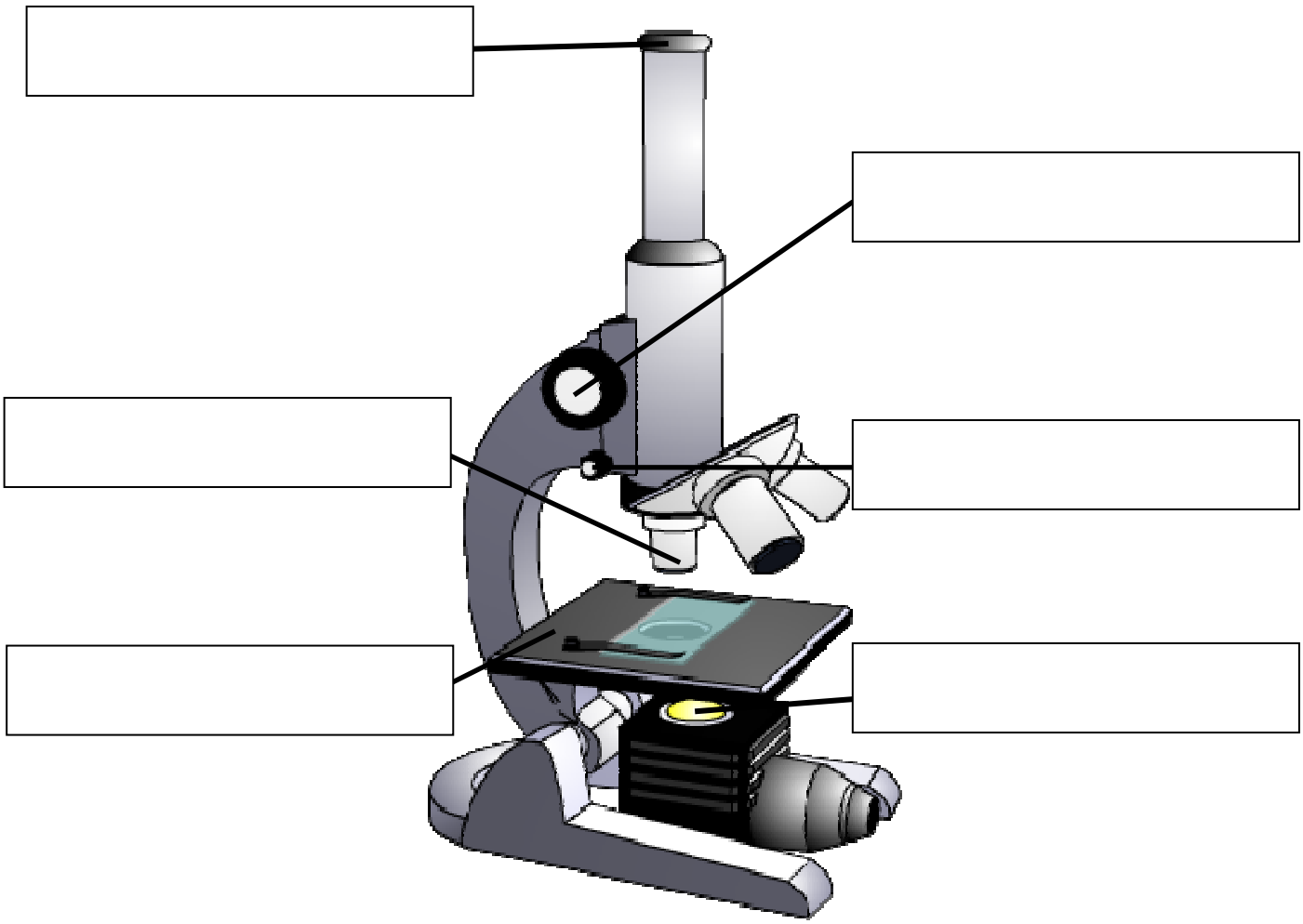

What are the parts of a microscope?

Fill in the diagram below…

Label the different parts of the microscope using the following words:

- objective lens
- eye piece lens
- coarse focusing wheel
- fine focusing wheel
- stage
- light source

Use the space below to write down the safety information about using a microscope your teacher tells you:

……..……..……

……..……..……

© Boardworks Ltd 2010