Solving Linear Equations

© Boardworks 2012

Information

Common core icons

This icon indicates a slide where the Standards for Mathematical Practice are being developed. Details of these are given in the Notes field.

MODELING

Slides containing examples of mathematical modeling are marked with this stamp.

This icon indicates an opportunity for discussion or group work.

The **Standards for Mathematical Practice** outlined in the Common Core State Standards for Mathematics describe varieties of expertise that mathematics educators at all levels should seek to develop in their students.

These are:

1) **Make sense of problems and persevere in solving them.**
2) **Reason abstractly and quantitatively.**
3) **Construct viable arguments and critique the reasoning of others.**
4) **Model with mathematics.**
5) **Use appropriate tools strategically.**
6) **Attend to precision.**
7) **Look for and make use of structure.**
8) **Look for and express regularity in repeated reasoning.**

This icon indicates that the slide contains activities created in Flash. These activities are not editable.

This icon indicates teacher's notes in the Notes field.

© Boardworks 2012

Combining like terms

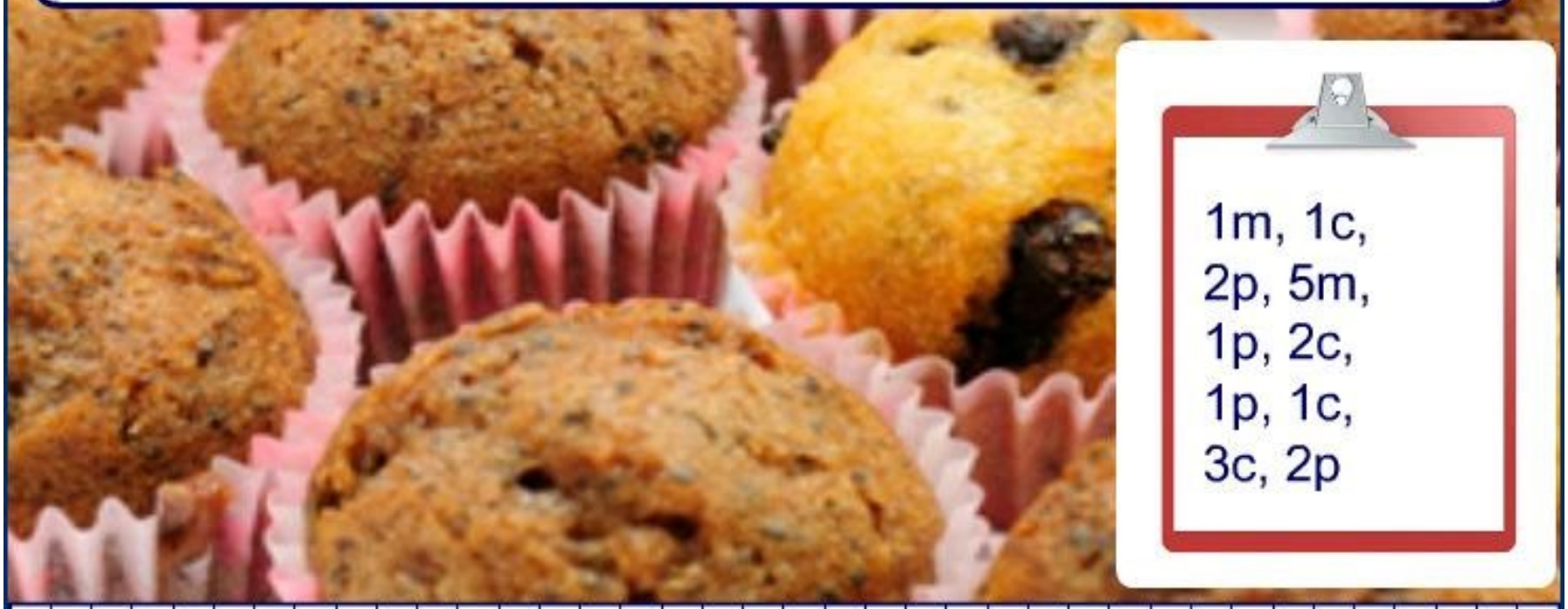

Jayla is working for her school's bake sale. She is selling muffins for $1 each, cupcakes for $2, and pastries for $3. She has made a note of each sale.

1m, 1c,
2p, 5m,
1p, 2c,
1p, 1c,
3c, 2p

© Boardworks 2012

Combining like terms with negatives

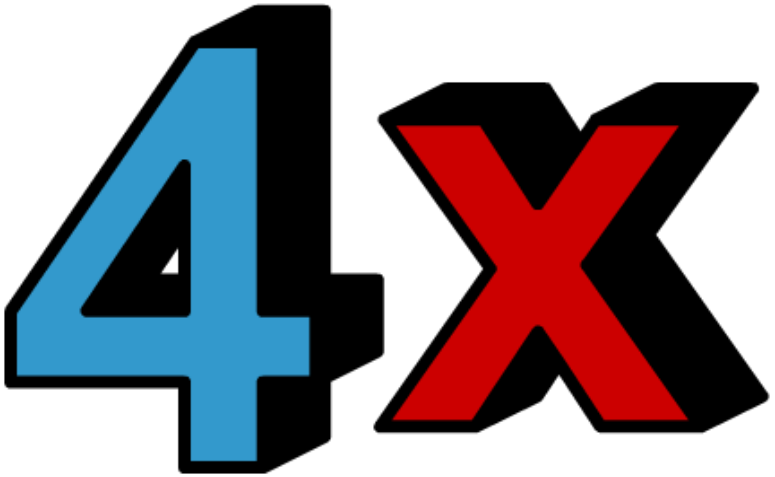

How can we combine like terms in this equation?

$$-4x + 2x + x = 50$$

$-4x$ is the same as $-x - x - x - x$

$2x$ is the same as $x + x$

We could write the equation as:

$$-x - x - x - x + x + x = 50$$

© Boardworks 2012

Combining like terms with negatives

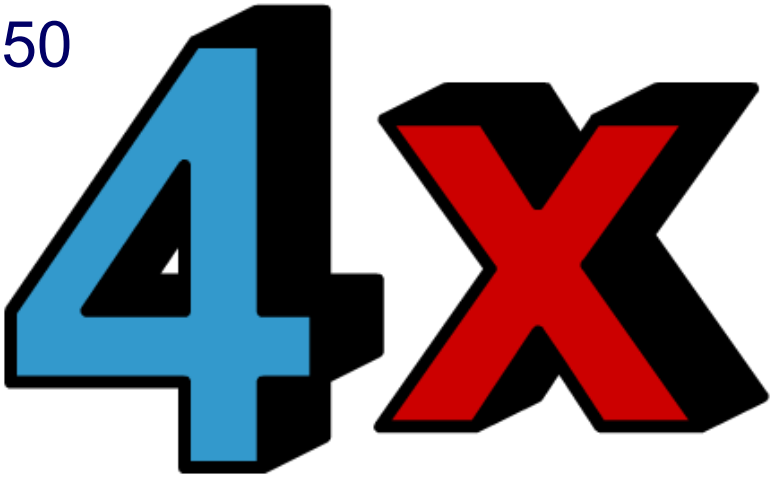

How can we simplify this?

$$-x - x - x - x + x + x + x = 50$$

$x - x = 0$, so:

$$-x - x - x + x + x = 50$$

$$-x - x + x = 50$$

$$-x = 50$$

Now we can solve the equation:

$$x = -50$$

© Boardworks 2012

Algebraic pyramids

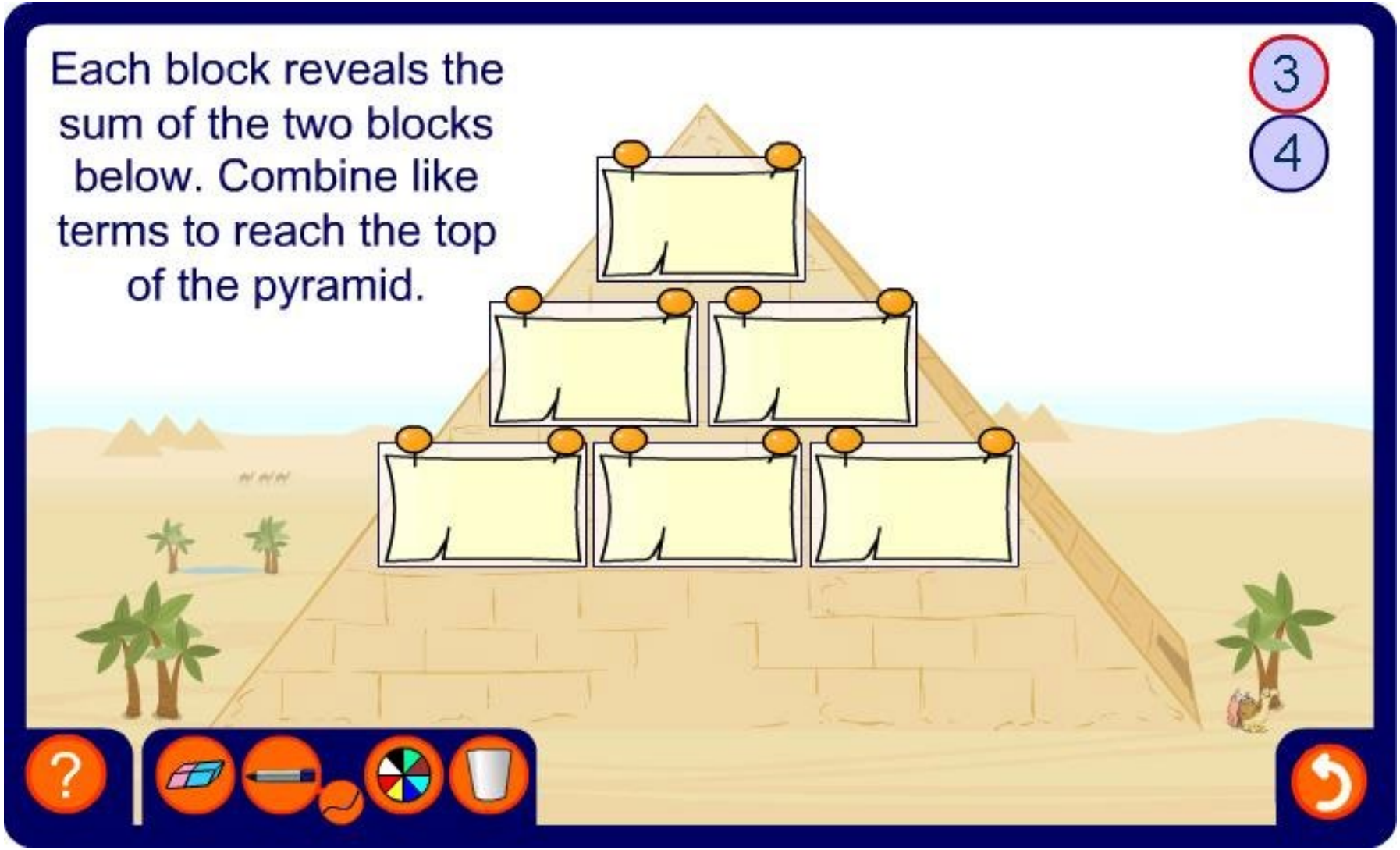

© Boardworks 2012

How could we combine like terms in this equation?

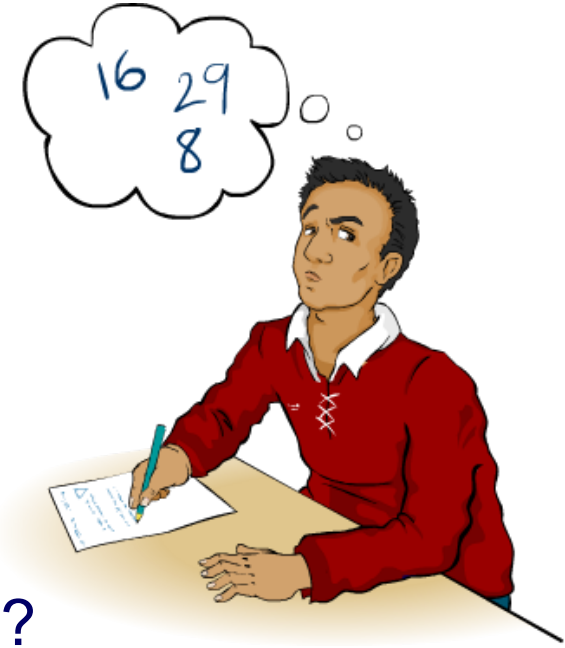

$x^2 + 2x + x + 2 + 2x^2 = 25$

Are x and x^2 like terms? Why or why not?

No. $2x$ means $x + x$,

but $2x^2$ means $(x \cdot x) + (x \cdot x)$.

Can we combine x^2 and $2x^2$? Why or why not?

Yes.

$x^2 + 2x^2$ is the same as $(x \cdot x) + (x \cdot x) + (x \cdot x)$, or $3x^2$.

© Boardworks 2012

How could we simplify the equation?

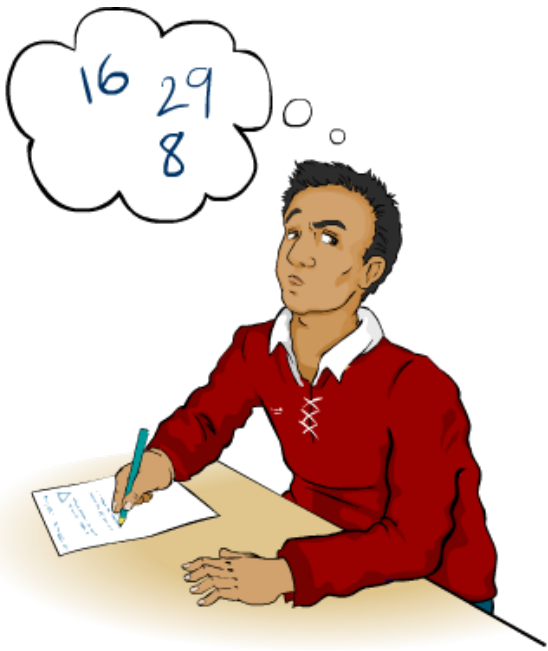

$x^2 + 2x + x + 2 + 2x^2 = 25$

Combine like terms.

$x^2 + 2x + x + 2 + 2x^2 = 25$

↓

$3x^2 + 2x + x + 2 = 25$

↓

$3x^2 + 3x + 2 = 25$

Subtract 2 from both sides.

$3x^2 + 3x = 23$

© Boardworks 2012

Algebraic magic square

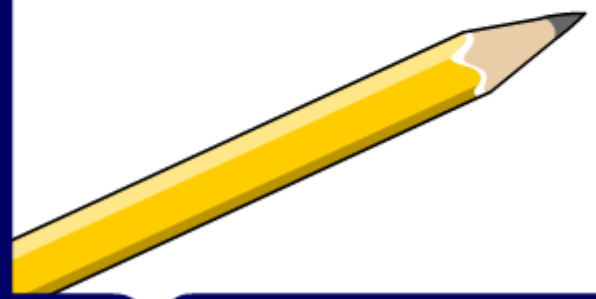

In a magic square, each row, column and diagonal has the same sum.
Press the boxes to reveal some of the expressions and figure out the ones that are missing.

1
2
3

© Boardworks 2012

Commutative Property

The **commutative property** means that when you add or multiply, the order of the numbers does not matter.

For example, with numbers:

$2 + 3 = 3 + 2$ $\quad$ $5 = 5$

or

$8 \cdot 3 = 3 \cdot 8$ $\quad$ $24 = 24$

With variables:

$a + b = b + a$

$ab = ba$

Press the "=" button to show an example step by step.

© Boardworks 2012

Parentheses in equations

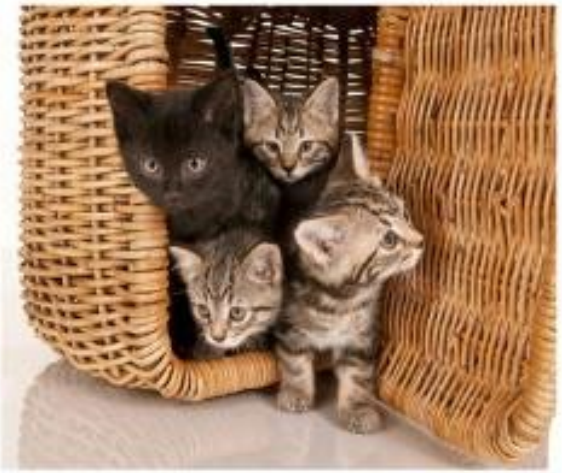

Lucy's cat has just had 4 kittens. Lucy needs to buy each kitten a food bowl (f). There is a sale for \$1 off each food bowl. If she spends \$6 in total, how much does a food bowl normally cost?

© Boardworks 2012

Algebraic multiplication square

Use this table to multiply the algebraic terms.
Press on the empty spaces to reveal the answers.

×	-1	$2b$	-6
$-6a+6b$			
$7a+4b$			
$6-9a$			
$7a-1$			
$-4a-8b$			

© Boardworks 2012

Matching equivalent expressions

$8a+12b$	$6(a-2b)$	$12a-4b$	$6a+3b$	$6a+12b$
$4a-4b$	$4(3a-b)$	$2(2a+3b)$	$7(2a+b)$	$6a-12b$
$4(2a+3b)$	$3a+6b$	$6(a+2b)$	$3(a+2b)$	$4(a-b)$
$3(2a+b)$	$14a+7b$	$15a-20b$	$4a+6b$	$5(3a-4b)$

Press to match the equivalent expressions.

1

2

© Boardworks 2012

I'm thinking of a number…

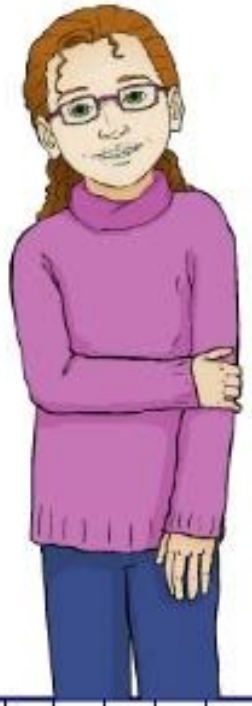

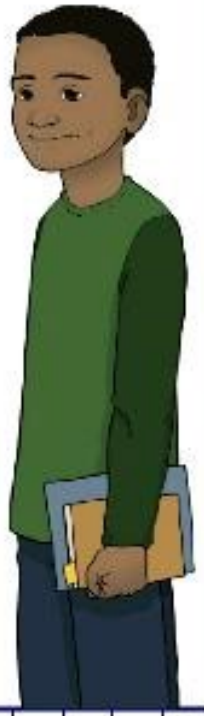

Dominic and Madison are playing a game. One of them gives clues about a number, and the other has to guess the number.

© Boardworks 2012

How many solutions?

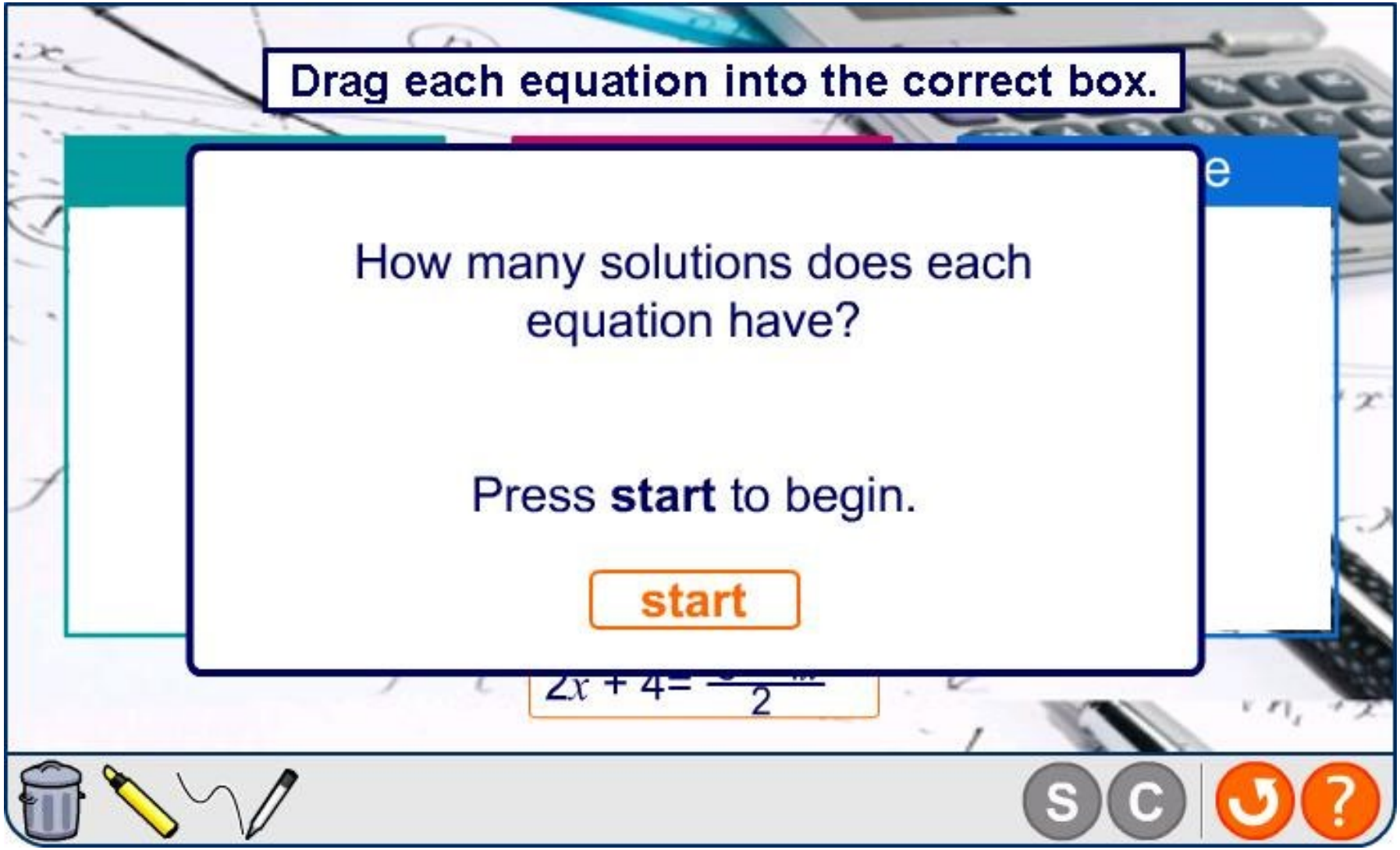

© Boardworks 2012