Equation of a Circle

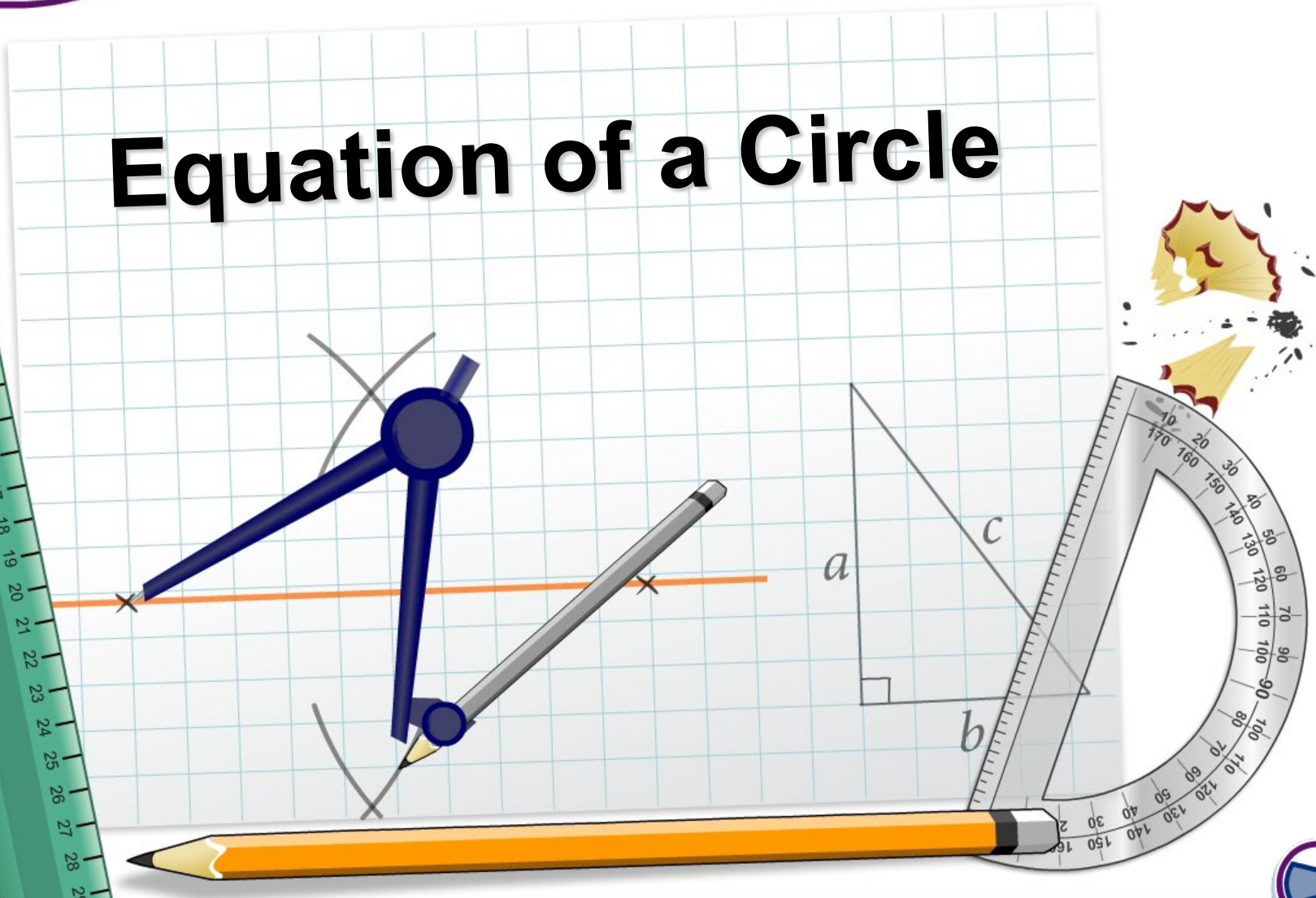

© Boardworks 2012

Information

Common core icons

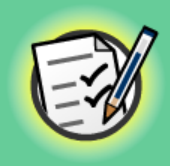

This icon indicates a slide where the Standards for Mathematical Practice are being developed. Details of these are given in the Notes field.

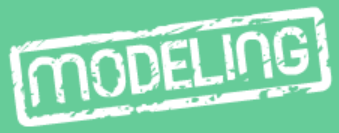

Slides containing examples of mathematical modeling are marked with this stamp.

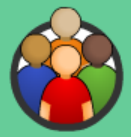

This icon indicates an opportunity for discussion or group work.

The **Standards for Mathematical Practice** outlined in the Common Core State Standards for Mathematics describe varieties of expertise that mathematics educators at all levels should seek to develop in their students.

These are:

1) **Make sense of problems and persevere in solving them.**
2) **Reason abstractly and quantitatively.**
3) **Construct viable arguments and critique the reasoning of others.**
4) **Model with mathematics.**
5) **Use appropriate tools strategically.**
6) **Attend to precision.**
7) **Look for and make use of structure.**
8) **Look for and express regularity in repeated reasoning.**

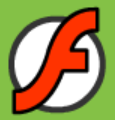

This icon indicates that the slide contains activities created in Flash. These activities are not editable.

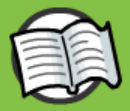

This icon indicates teacher's notes in the Notes field.

© Boardworks 2012

The equation of a circle

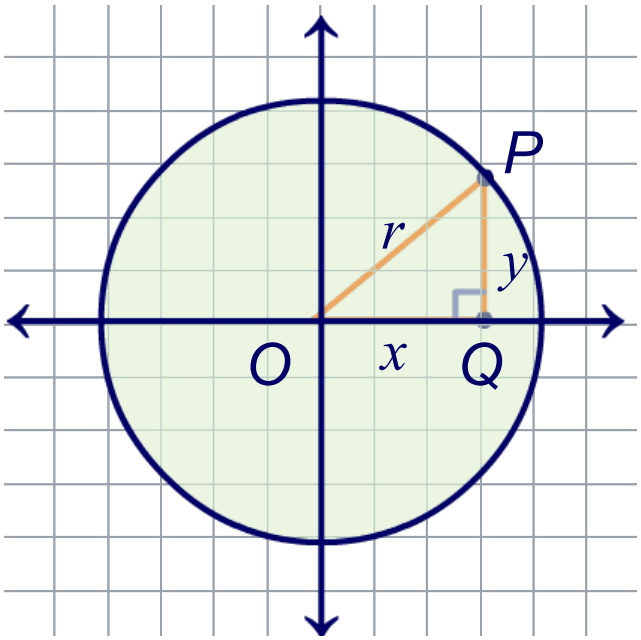

A circle is drawn with its center at the origin O and radius r.

Show that the equation of the circle is $x^2 + y^2 = r^2$.

For any point $P(x, y)$ on the circle, $OP = r$.

If Q is the point $(x, 0)$ forming a right triangle with O and P, then $OQ = x$ and $PQ = y$.

use the Pythagorean Theorem:

$$OQ^2 + PQ^2 = OP^2$$

so: $\boxed{x^2 + y^2 = r^2}$

© Boardworks 2012

Transfomations of a circle

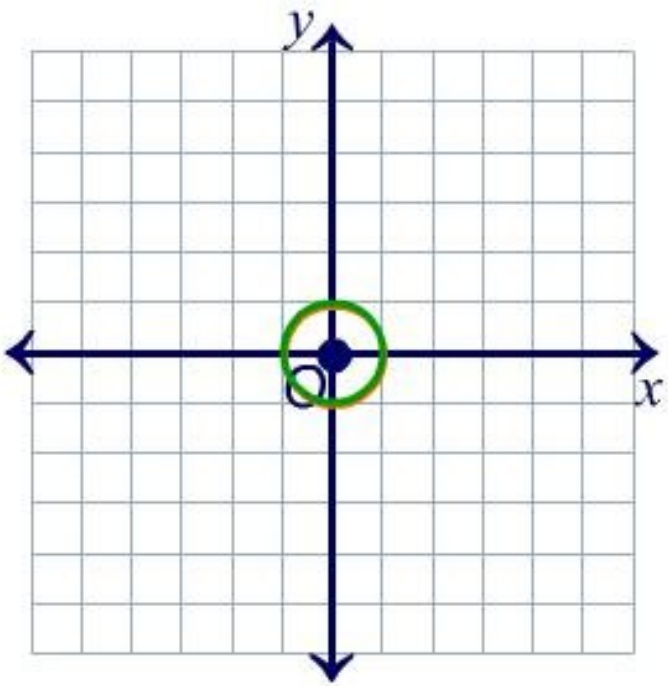

Change the radius and drag the orange circle to explore transformations of a circle.

$$x^2 + y^2 = 0^2$$

$$(x + 0)^2 + (y + 0)^2 = 1^2$$

© Boardworks 2012

The equation of a circle

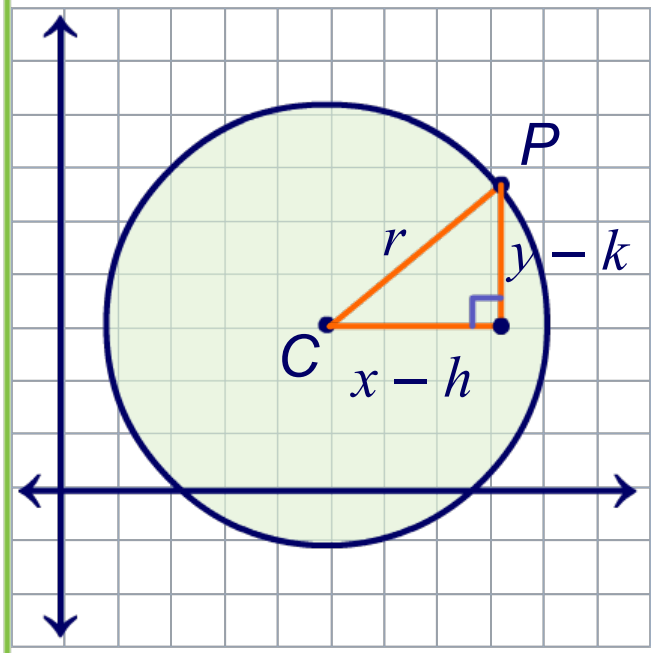

Suppose a circle is not centered at the origin, but the center C is the point (h, k).

Prove the equation of the circle is $(x - h)^2 + (y - k)^2 = r^2$

For any point $P(x, y)$ on the circle, $CP = r$.

The vertical distance from C to P is $y - k$.

The horizontal distance from C to P is $x - h$.

use the Pythagorean Theorem:

$$(x - h)^2 + (y - k)^2 = CP^2$$

so: $$\boxed{(x - h)^2 + (y - k)^2 = r^2}$$

© Boardworks 2012

Find the equation

What is the equation of the circle?

Question 1/5:

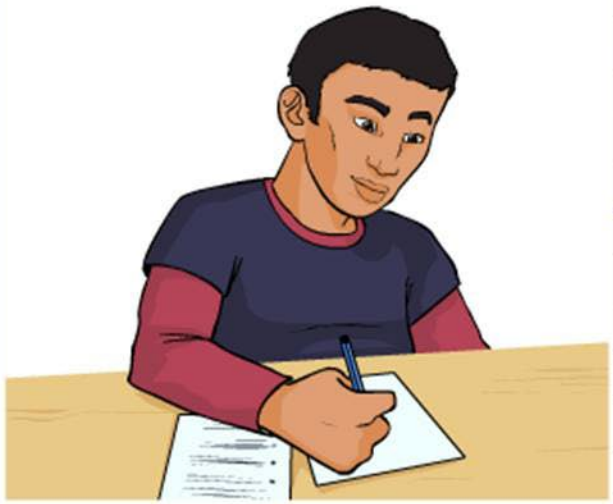

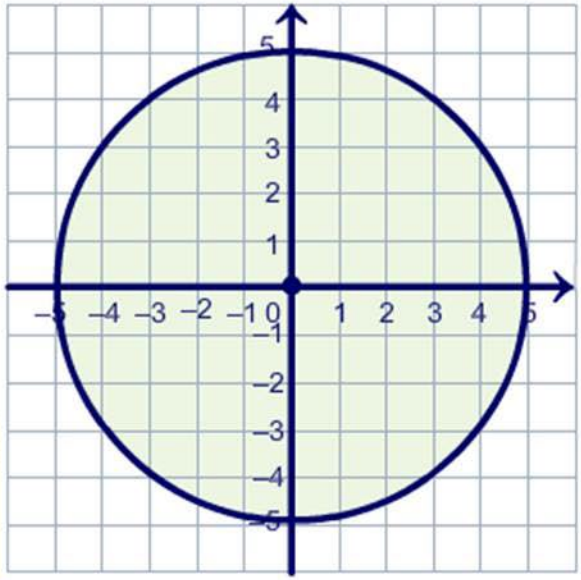

A) $(x + 1)^2 + (y - 1)^2 = 5$

B) $x^2 + (y + 1)^2 = 25$

C) $x^2 + y^2 = 5$

D) $x^2 + y^2 = 25$

© Boardworks 2012

The equation of a circle

The equation of a circle of radius r centered on the point (a, b) is $(x - a)^2 + (y - b)^2 = r^2$. This can be written in other forms.

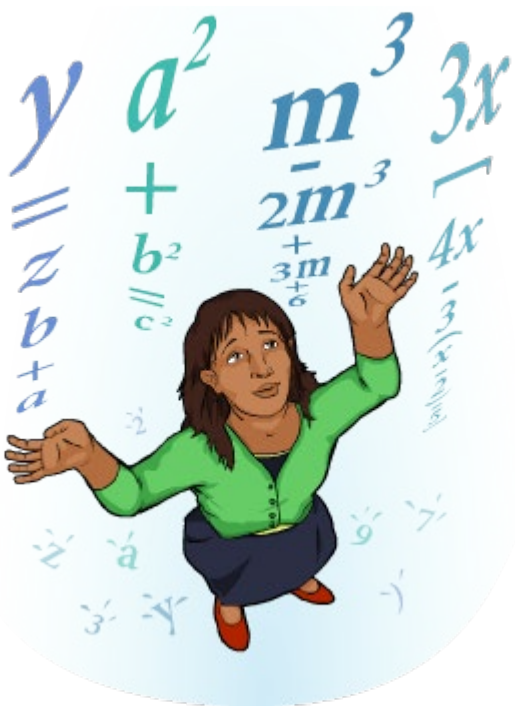

expand the equation:

$$(x - a)^2 + (y - b)^2 = r^2$$

$$x^2 - 2ax + a^2 \quad + y^2 - 2by + b^2 \quad = r^2$$

rearrange:

$$x^2 + y^2 - 2ax - 2by + a^2 + b^2 - r^2 = 0$$

since a, b and r are constants, write c for $a^2 + b^2 - r^2$:

$$\boxed{x^2 + y^2 - 2ax - 2by + c = 0}$$

© Boardworks 2012

Example

a) Write down the equation of the circle with center (3, 1) and radius $\sqrt{5}$.
b) Show that the point (4, –1) lies on the circle.

a) put the known information in the general equation of a circle:

$$(x - a)^2 + (y - b)^2 = r^2$$

$a = 3$, $b = 1$, and $r = \sqrt{5}$, so the equation of the circle is:

$$(x - 3)^2 + (y - 1)^2 = 5$$

b) The point (4, –1) lies on the circle if $x = 4$, $y = -1$ satisfies the equation of the circle.

substitute: $(4 - 3)^2 + (-1 - 1)^2 = 5$

$$1^2 + (-2)^2 = 5$$

$$1 + 4 = 5 \checkmark$$

Therefore, the point (4, –1) does lie on the circle.

© Boardworks 2012

Finding the center and the radius

The equation of a circle can be used to find the coordinates of its center and the length of its radius.

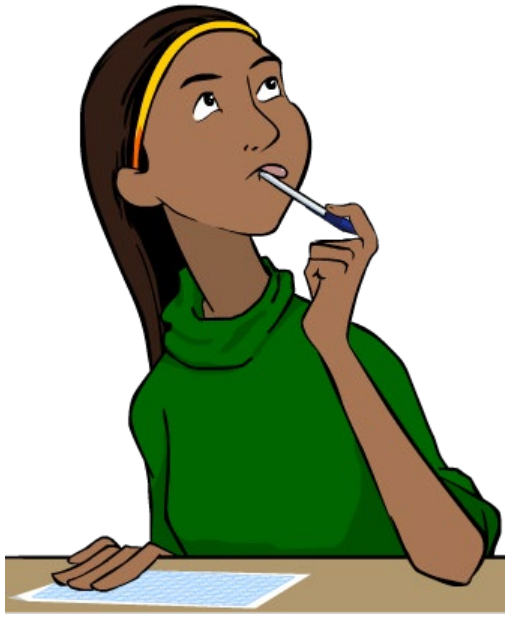

Find the center and the radius of a circle with the equation

$$(x - 2)^2 + (y + 7)^2 = 64$$

Compare this to the general form of the equation of a circle of radius r centered on the point (a, b):

$$(x - a)^2 + (y - b)^2 = r^2$$

$$(x - 2)^2 + (y + 7)^2 = 64$$

So $a = 2$, $b = -7$ and $r^2 = 64$.

The center is at the point $(2, -7)$ and the radius is 8.

© Boardworks 2012

Finding the center and the radius

Find the center and the radius of a circle with the equation

$$x^2 + y^2 + 4x - 6y + 9 = 0$$

Complete the square to write the equation in the form $(x - a)^2 + (y - b)^2 = r^2$.

rearrange the equation to put the x terms and the y terms together:

$$x^2 + 4x + y^2 - 6y + 9 = 0$$

complete the square for the x terms and then for the y terms:

$$x^2 + 4x = (x + 2)^2 - 4 \qquad y^2 - 6y = (y - 3)^2 - 9$$

substitute these expressions into the equation and simplify:

$$(x + 2)^2 - 4 + (y - 3)^2 - 9 + 9 = 0$$

$$(x + 2)^2 + (y - 3)^2 = 4$$

$$(x + 2)^2 + (y - 3)^2 = 2^2$$

The center is at the point (–2, 3) and the radius is 2.

© Boardworks 2012

Practice

Match the equation to the center and radius of the circle

$x^2 + y^2 - 6y - 16 = 0$	$(0, 3)$ and $r = 5$
$x^2 + y^2 - 12x + 14y + 84 = 0$	$(-1, 9)$ and $r = 10$
$x^2 + y^2 + 8x - 4y + 11 = 0$	$(6, -7)$ and $r = 1$
$x^2 + y^2 - 4x + 6y - 276 = 0$	$(-4, 2)$ and $r = 3$
$x^2 + y^2 + 2x - 18y - 18 = 0$	$(2, -3)$ and $r = 17$

© Boardworks 2012